5.451 F2005
Problem Set 3.

1.

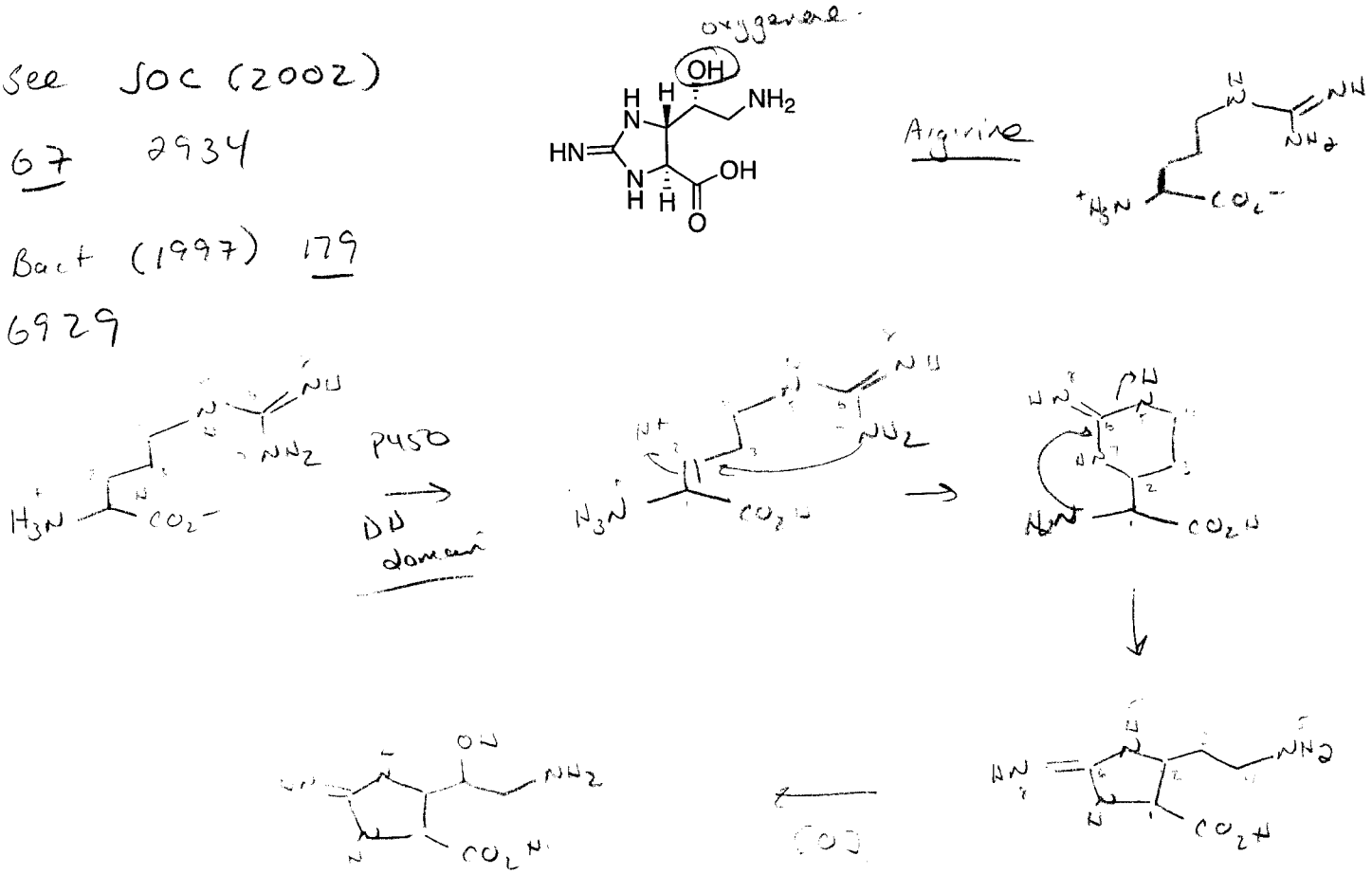

(25 pts) Using your knowledge of the 20 proteogenic amino acids, propose the starting material as well as a mechanism of biosynthesis for the following alkaloid. General acid bases catalysis and an oxygenase reaction is utilized.

See JOC (2002) 67 2934

J Bact (1997) 179 6929

Professor Sarah O'Connor
Massachusetts Institute of Technology

5.451 F2005
Problem Set 3.

2.

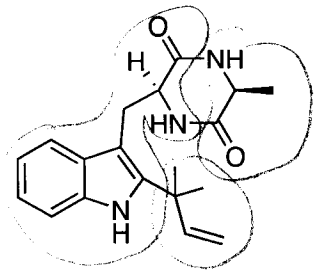

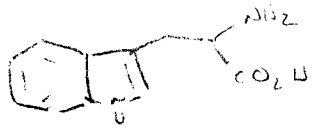

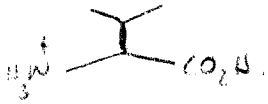

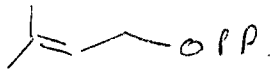

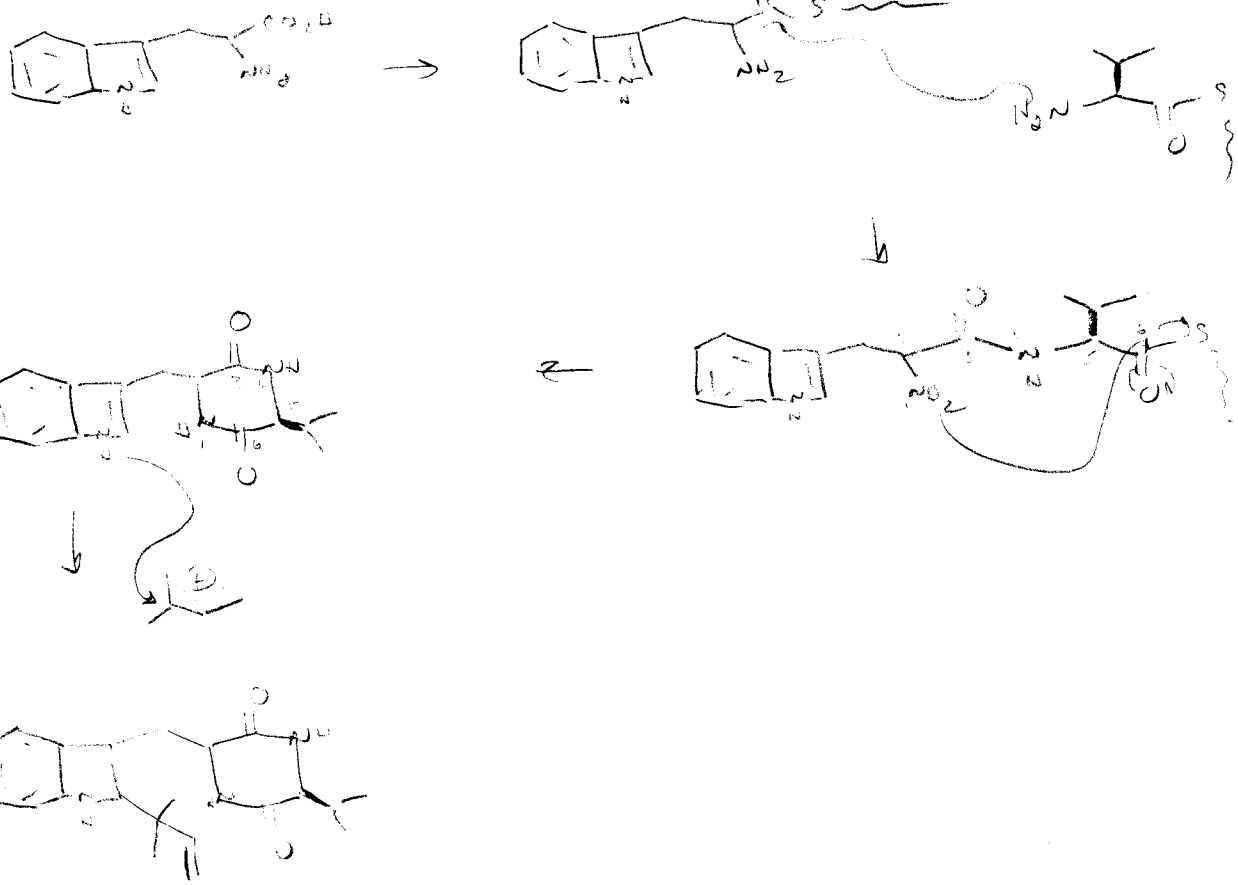

(25 pts) Propose 3 naturally occuring starting materials and a mechanism (using general acid/base catalysis) for assembling them to yield the following alkaloid.

Professor Sarah O'Connor
Massachusetts Institute of Technology

5.451 F2005
Problem Set 3.

3.

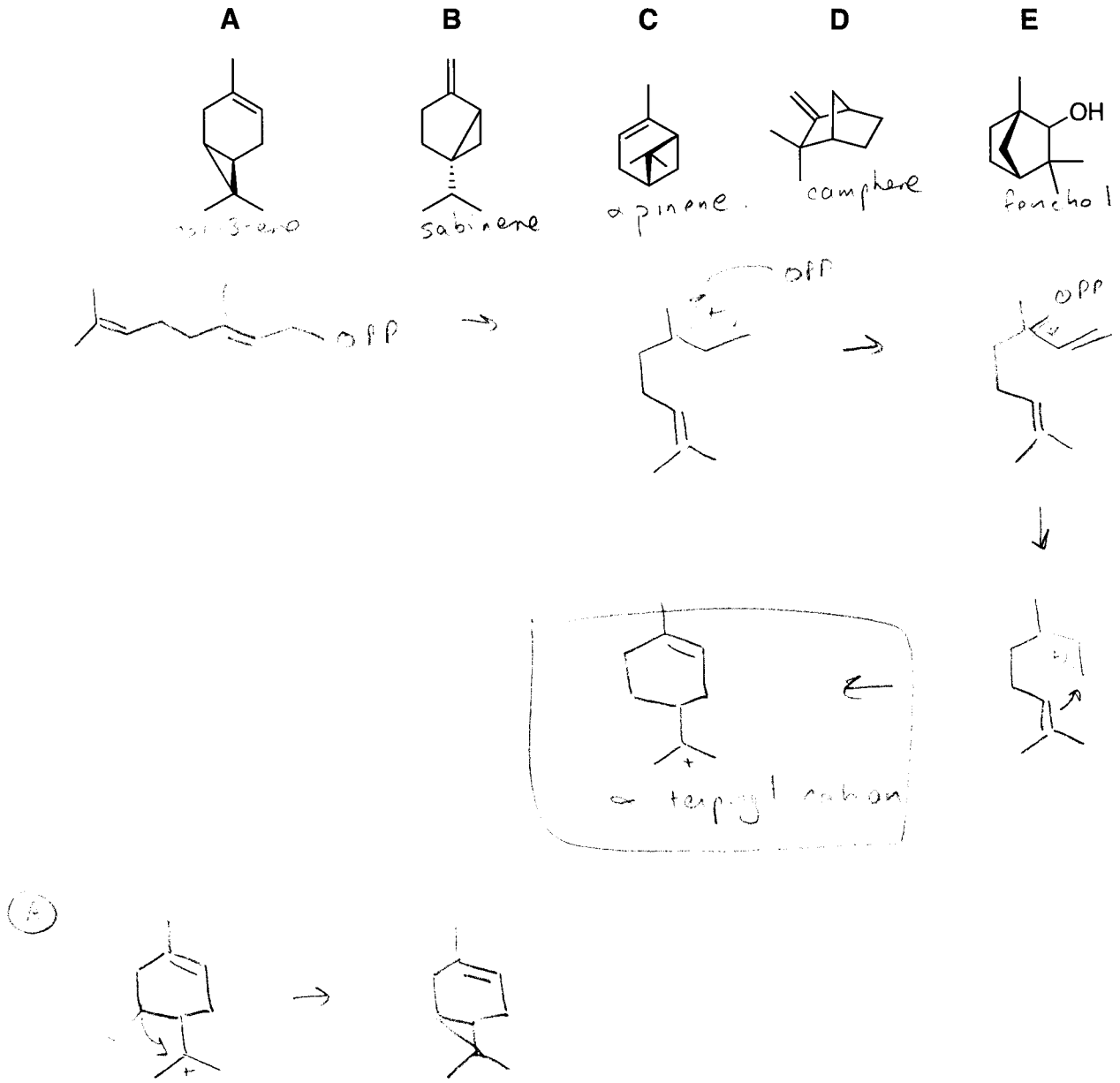

(25 pts) **A-E.** Monoterpene biosynthesis. Draw the mechanism of biosynthesis for each of the following monoterpenes starting from geranyl diphosphate. Include all intermediates and utilize arrows to indicate the flow of electrons. These reactions are enzymatically catalyzed by a terpene cyclase, so utilize general acid/base catalysis.

Professor Sarah O'Connor
Massachusetts Institute of Technology

B

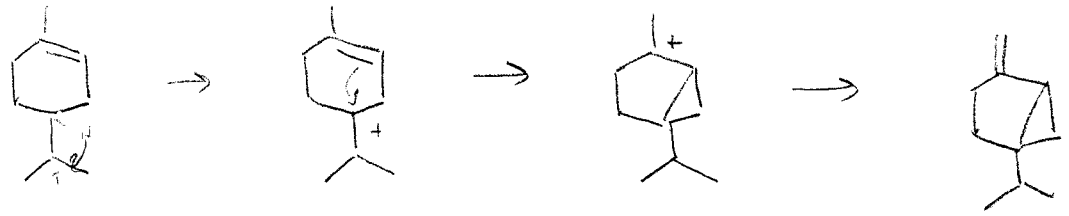

C

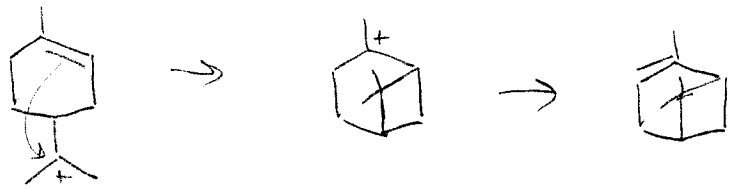

D

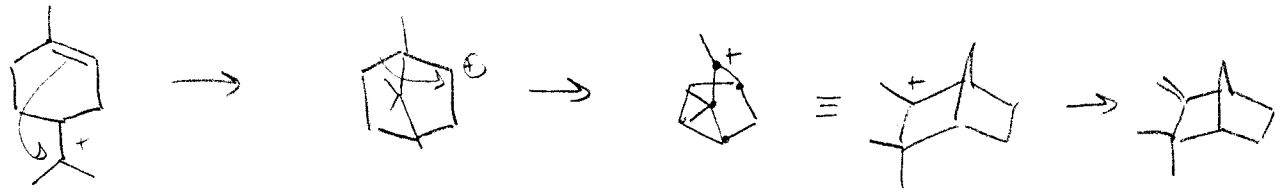

E

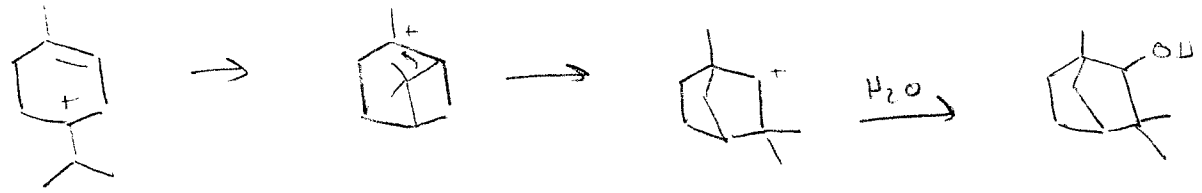

Professor Sarah O'Connor
Massachusetts Institute of Technology

See Phytochemistry 2005 65 2261 2273

5.451 F2005
Problem Set 3.

4.

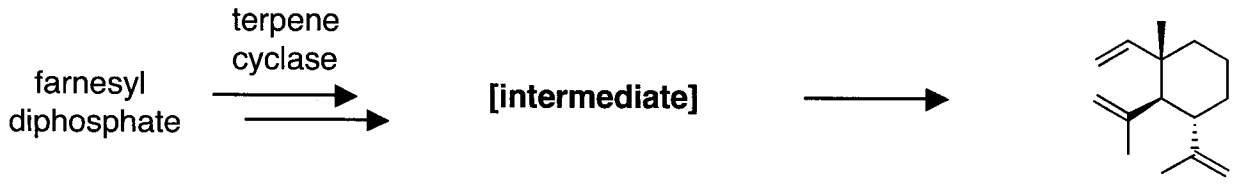

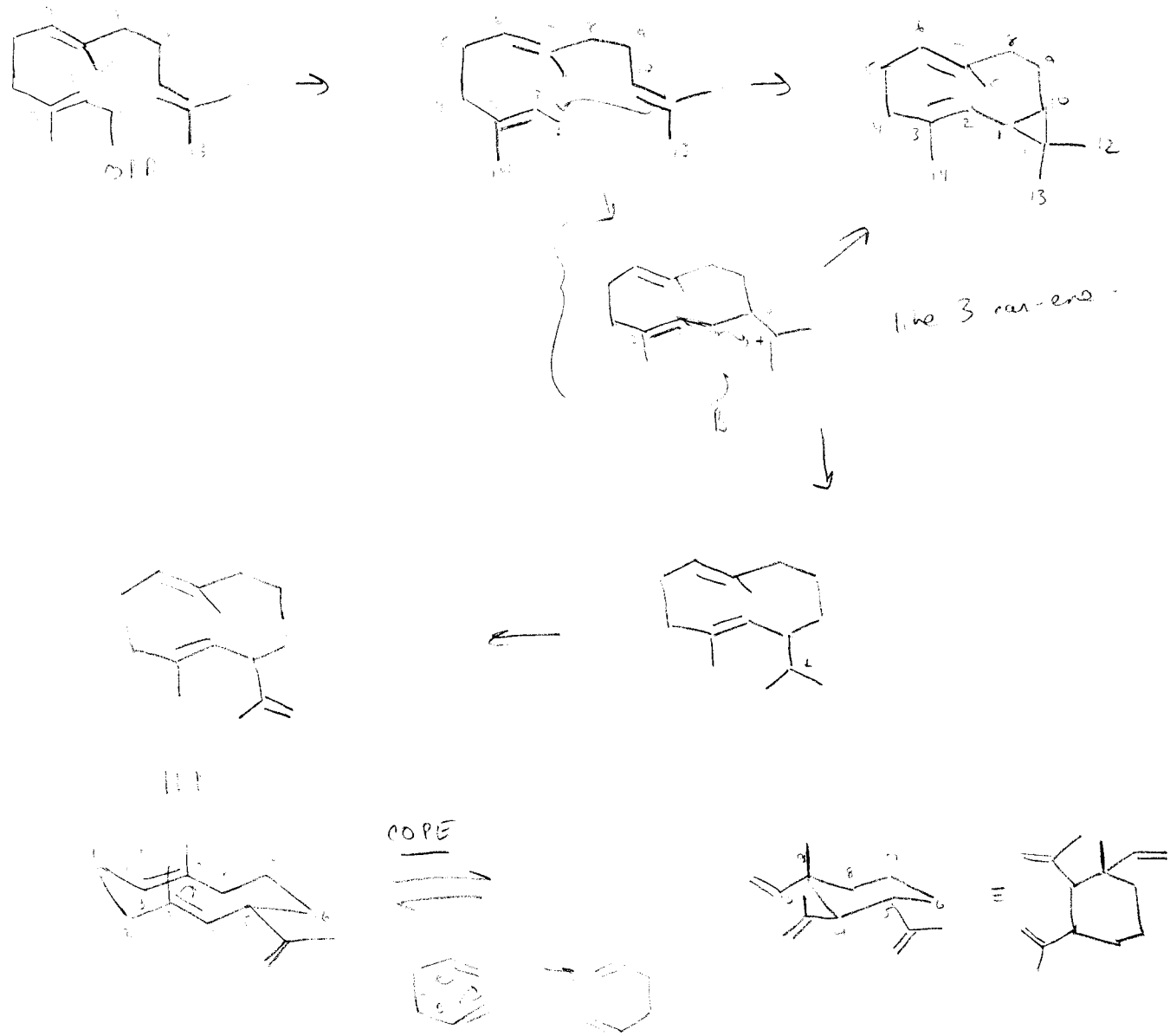

(25 pts) Sesquiterpene biosynthesis. Propose a detailed mechanism of biosynthesis from farnesyl diphosphate for the following unusual sesquiterpene. (The last step that converts the intermediate to the final product is not typically observed in terpene biosynthesis.)

Professor Sarah O'Connor
Massachusetts Institute of Technology