6.003: Signals and Systems

Feedback, Poles, and Fundamental Modes

September 15, 2011

Homework

Doing the homework is essential to understanding the content.

Weekly Homework Assigments

- tutor (exam-type) problems:
  answers are automatically checked to provide quick feedback
- engineering design (real-world) problems:
  graded by a human

Learning doesn't end when you have submitted your work!

- solutions will be posted on Wednesdays at 5pm
- read solutions to find errors and to see alternative approaches
- mark the errors in your previously submitted work
- submit the markup by Friday at 5pm
- **identify ALL errors and get back half of the points you lost!**

Last Time: Multiple Representations of DT Systems

Verbal descriptions: preserve the rationale.

> "To reduce the number of bits needed to store a sequence of large numbers that are nearly equal, record the first number, and then record successive differences."

Difference equations: mathematically compact.

$$y[n] = x[n] - x[n-1]$$

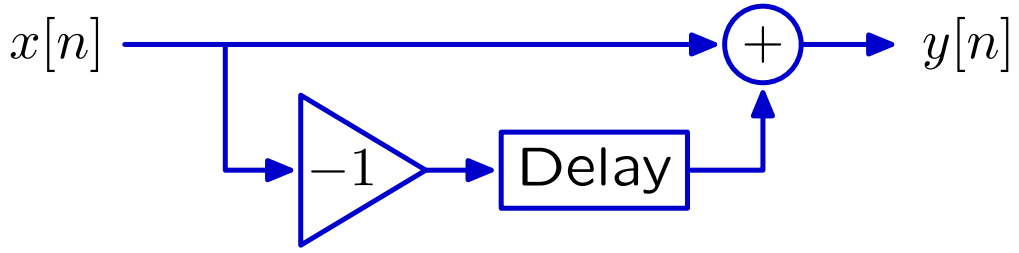

Block diagrams: illustrate signal flow paths.

Operator representations: analyze systems as polynomials.

$$Y = (1 - \mathcal{R})\, X$$

Last Time: Feedback, Cyclic Signal Paths, and Modes

Systems with signals that depend on previous values of the same signal are said to have **feedback**.

Example: The accumulator system has feedback.

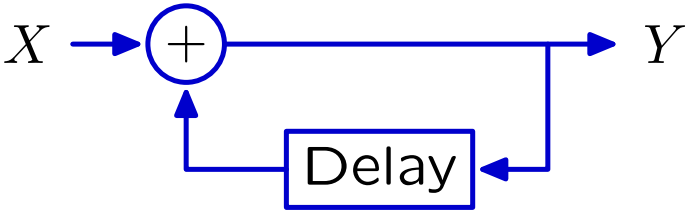

By contrast, the difference machine does not have feedback.

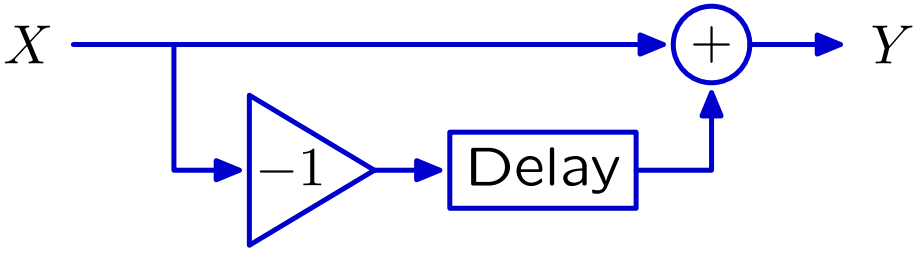

Last Time: Feedback, Cyclic Signal Paths, and Modes

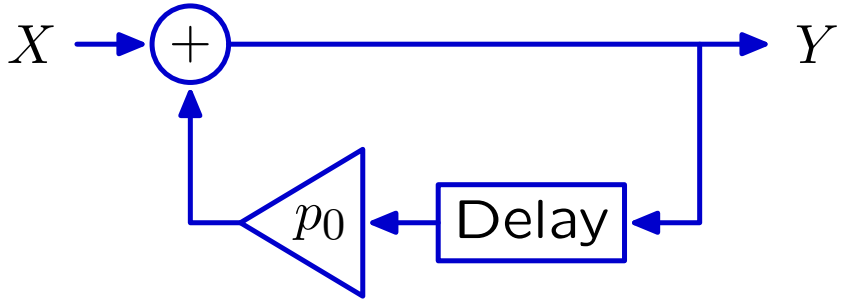

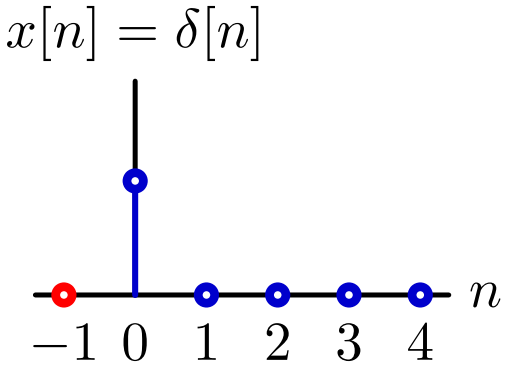

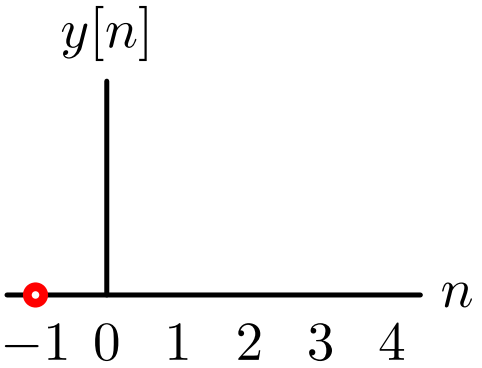

The effect of feedback can be visualized by tracing each cycle through the cyclic signal paths.

Each cycle creates another sample in the output.

Last Time: Feedback, Cyclic Signal Paths, and Modes

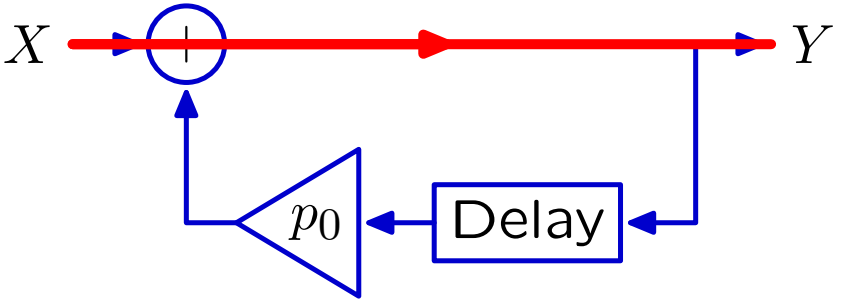

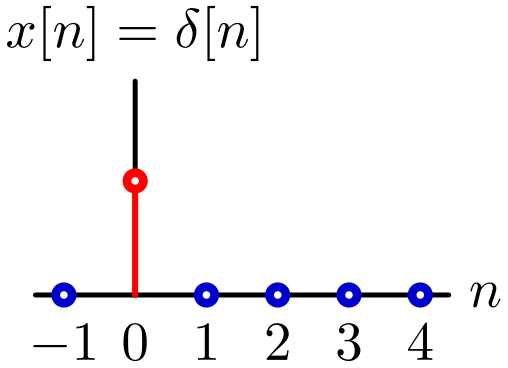

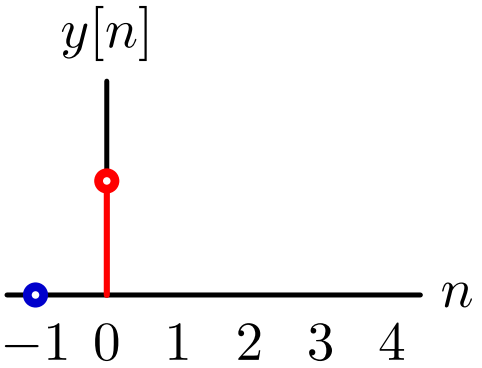

The effect of feedback can be visualized by tracing each cycle through the cyclic signal paths.

Each cycle creates another sample in the output.

Last Time: Feedback, Cyclic Signal Paths, and Modes

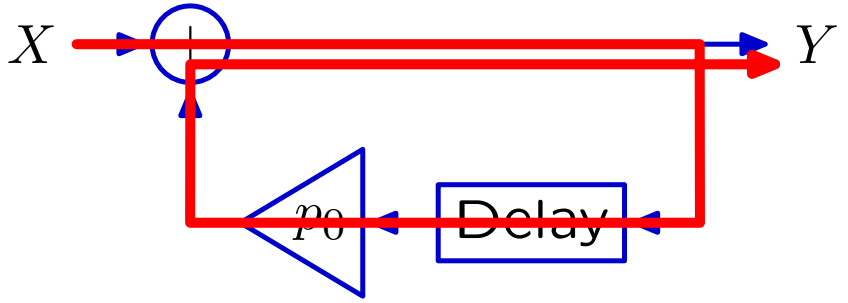

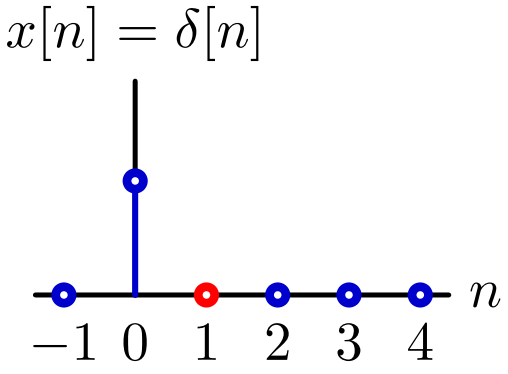

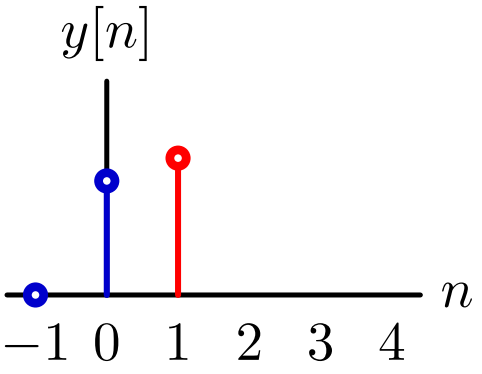

The effect of feedback can be visualized by tracing each cycle through the cyclic signal paths.

Each cycle creates another sample in the output.

Last Time: Feedback, Cyclic Signal Paths, and Modes

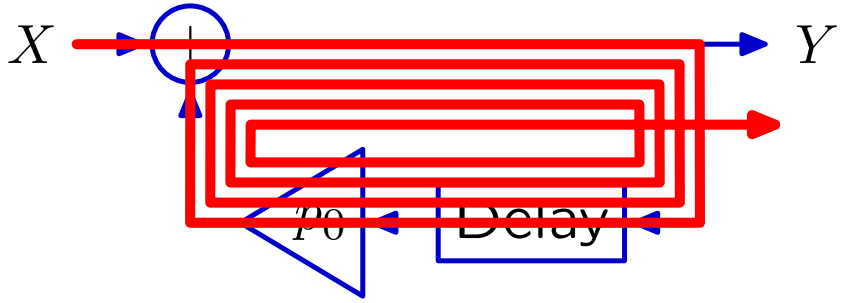

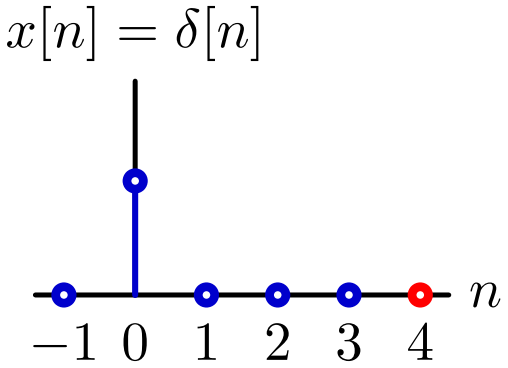

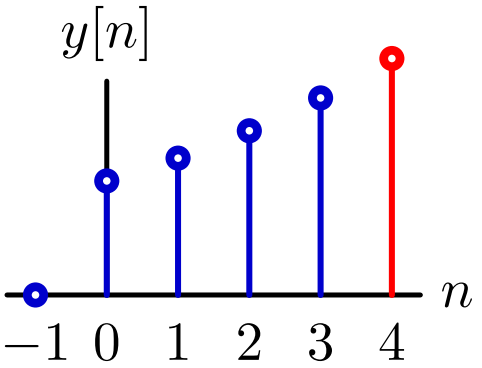

The effect of feedback can be visualized by tracing each cycle through the cyclic signal paths.

Each cycle creates another sample in the output.

The response will persist even though the input is transient.

Geometric Growth: Poles

These unit-sample responses can be characterized by a single number — the **pole** — which is the base of the geometric sequence.

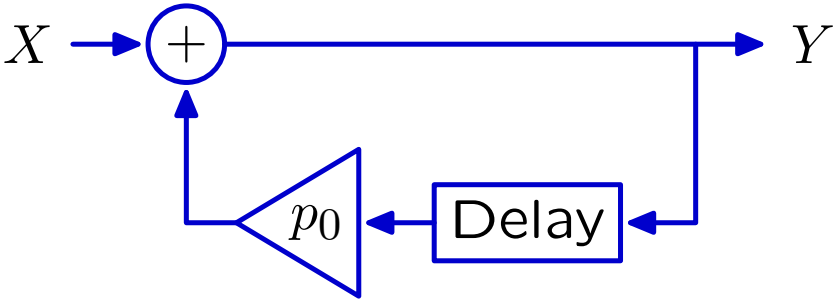

$$y[n] = \begin{cases} p_0^n, & \text{if } n >= 0; \\ 0, & \text{otherwise.} \end{cases}$$

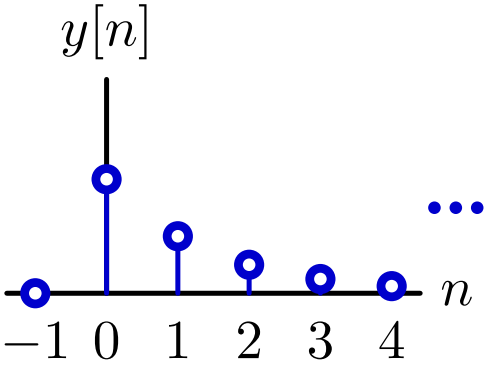

$p_0 = 0.5$

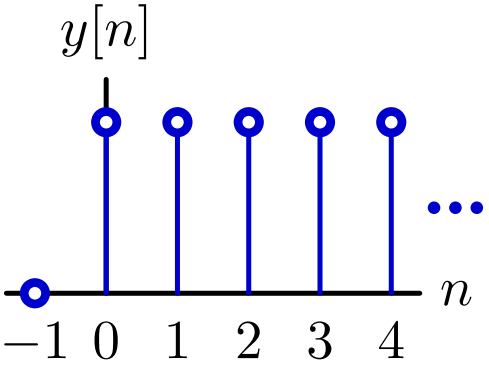

$p_0 = 1$

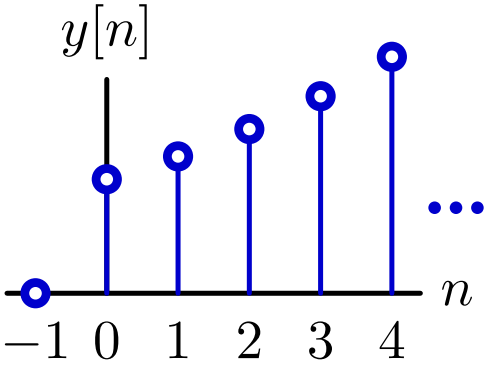

$p_0 = 1.2$

Check Yourself

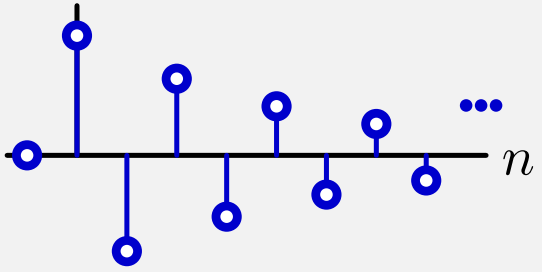

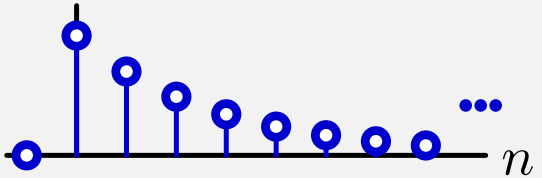

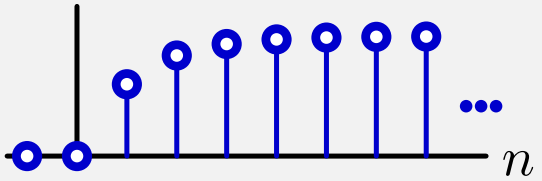

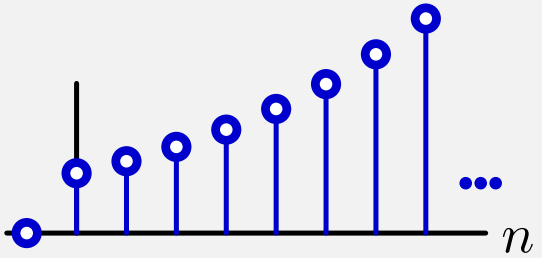

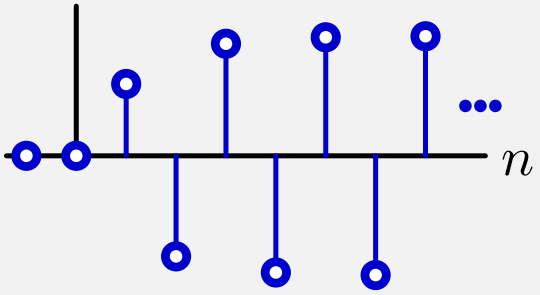

How many of the following unit-sample responses can be represented by a single pole?

Check Yourself

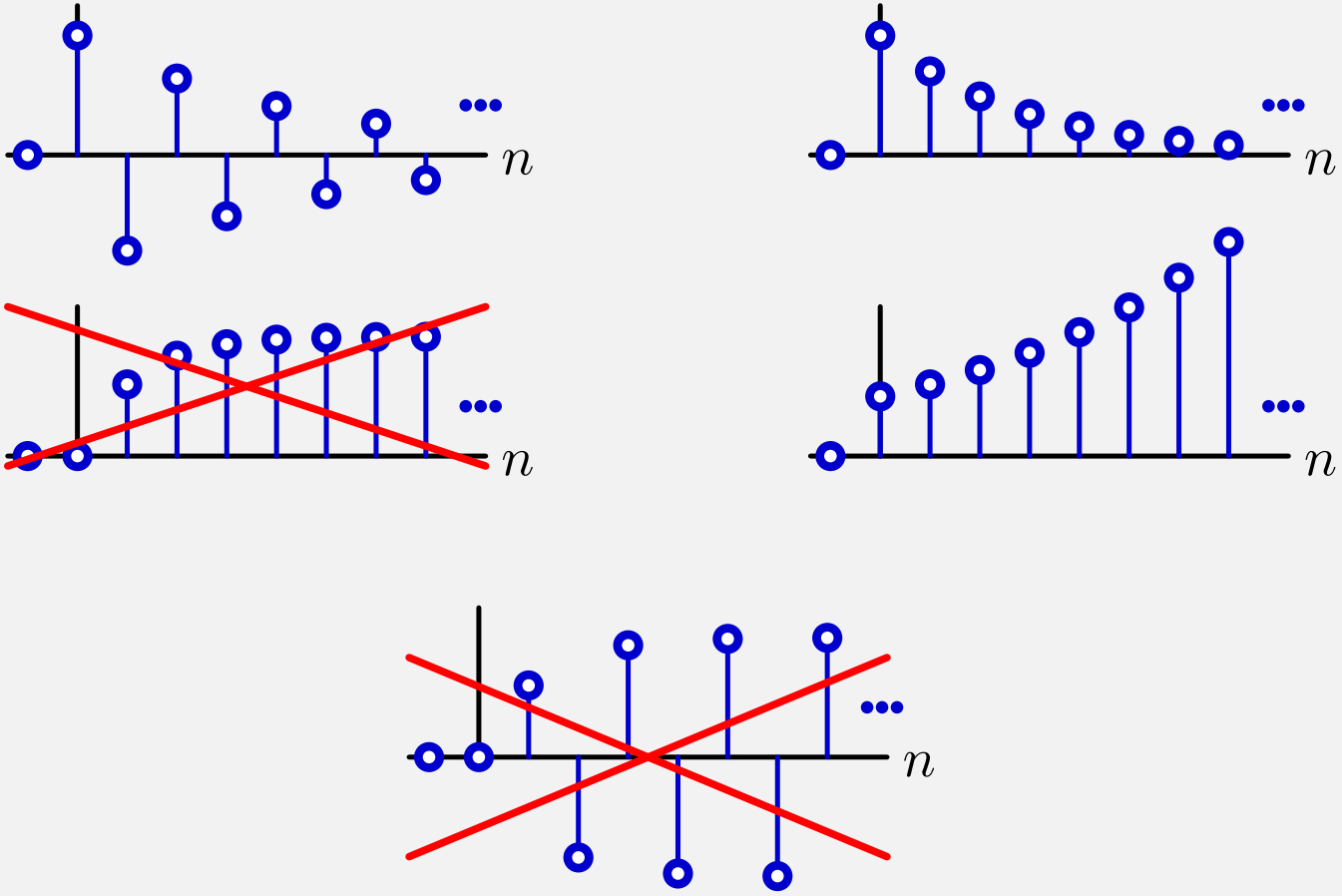

How many of the following unit-sample responses can be represented by a single pole? 3

Geometric Growth

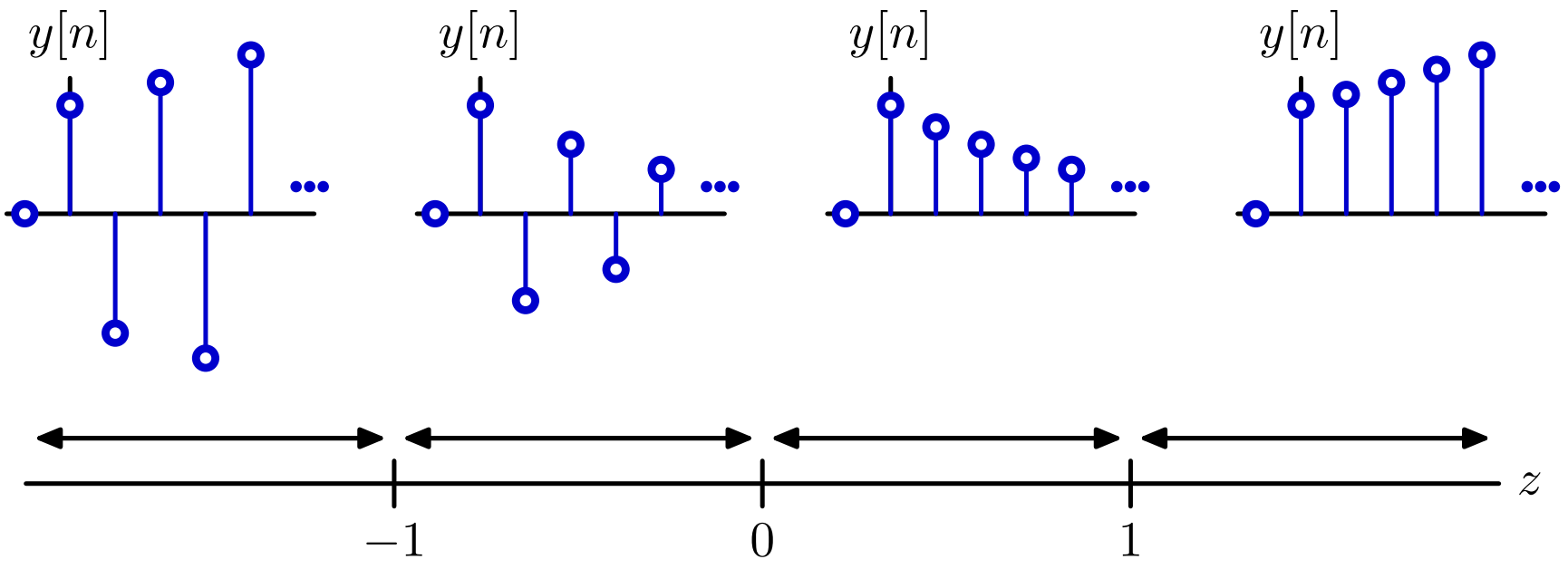

The value of p_0 determines the rate of growth.

$p_0 < -1$:	magnitude diverges, alternating sign
$-1 < p_0 < 0$:	magnitude converges, alternating sign
$0 < p_0 < 1$:	magnitude converges monotonically
$p_0 > 1$:	magnitude diverges monotonically

Second-Order Systems

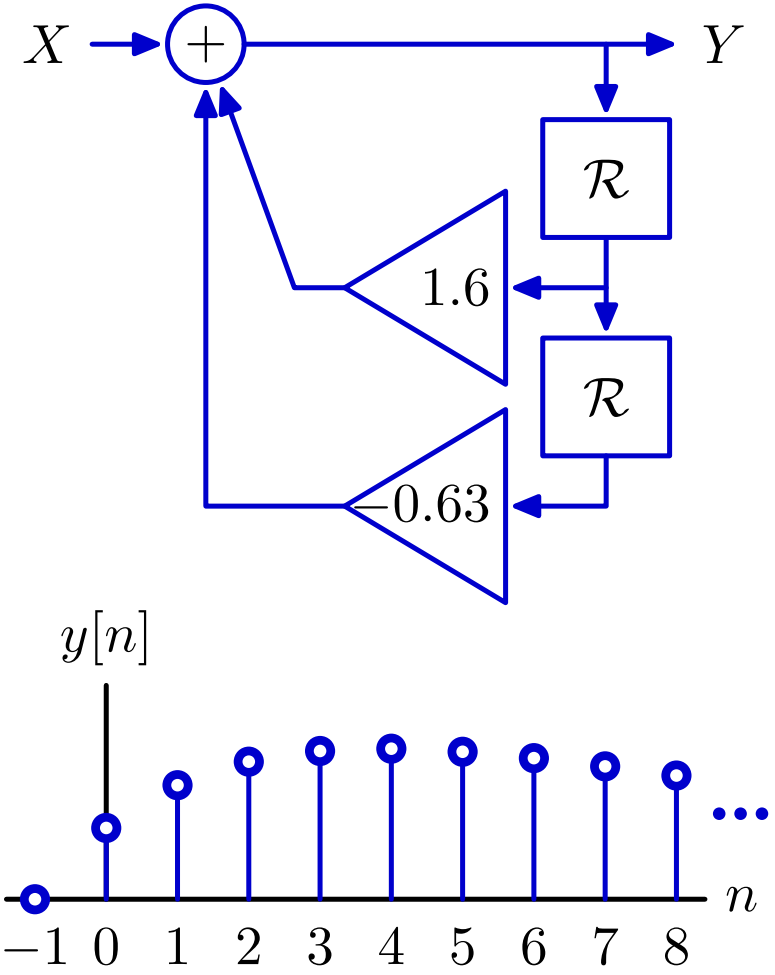

The unit-sample responses of more complicated cyclic systems are more complicated.

Not geometric. This response grows then decays.

Factoring Second-Order Systems

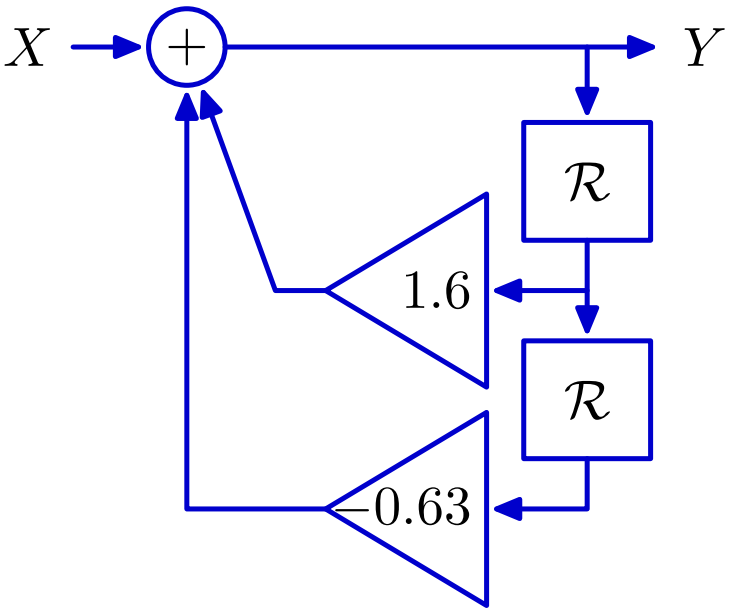

Factor the operator expression to break the system into two simpler systems (divide and conquer).

$$Y = X + 1.6\mathcal{R}Y - 0.63\mathcal{R}^2 Y$$

$$(1 - 1.6\mathcal{R} + 0.63\mathcal{R}^2)\, Y = X$$

$$(1 - 0.7\mathcal{R})(1 - 0.9\mathcal{R})\, Y = X$$

Factoring Second-Order Systems

The factored form corresponds to a cascade of simpler systems.

$$(1 - 0.7\mathcal{R})(1 - 0.9\mathcal{R})\,Y = X$$

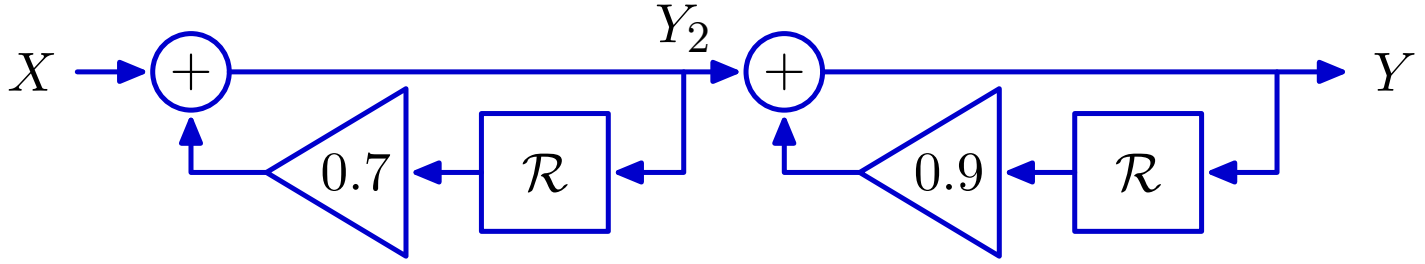

$$(1 - 0.7\mathcal{R})\,Y_2 = X \qquad (1 - 0.9\mathcal{R})\,Y = Y_2$$

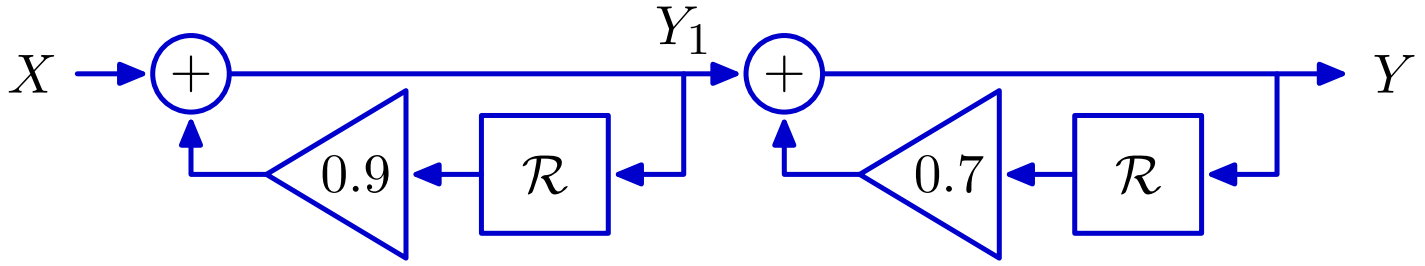

$$(1 - 0.9\mathcal{R})\,Y_1 = X \qquad (1 - 0.7\mathcal{R})\,Y = Y_1$$

The order doesn't matter (if systems are initially at rest).

Factoring Second-Order Systems

The unit-sample response of the cascaded system can be found by multiplying the polynomial representations of the subsystems.

$$\frac{Y}{X} = \frac{1}{(1-0.7\mathcal{R})(1-0.9\mathcal{R})} = \underbrace{\frac{1}{(1-0.7\mathcal{R})}} \times \underbrace{\frac{1}{(1-0.9\mathcal{R})}}$$

$$= \overbrace{(1+0.7\mathcal{R}+0.7^2\mathcal{R}^2+0.7^3\mathcal{R}^3+\cdots)} \times \overbrace{(1+0.9\mathcal{R}+0.9^2\mathcal{R}^2+0.9^3\mathcal{R}^3+\cdots)}$$

Multiply, then collect terms of equal order:

$$\frac{Y}{X} = 1 + (0.7+0.9)\mathcal{R} + (0.7^2 + 0.7\times 0.9 + 0.9^2)\mathcal{R}^2$$
$$+ (0.7^3 + 0.7^2\times 0.9 + 0.7\times 0.9^2 + 0.9^3)\mathcal{R}^3 + \cdots$$

Multiplying Polynomial

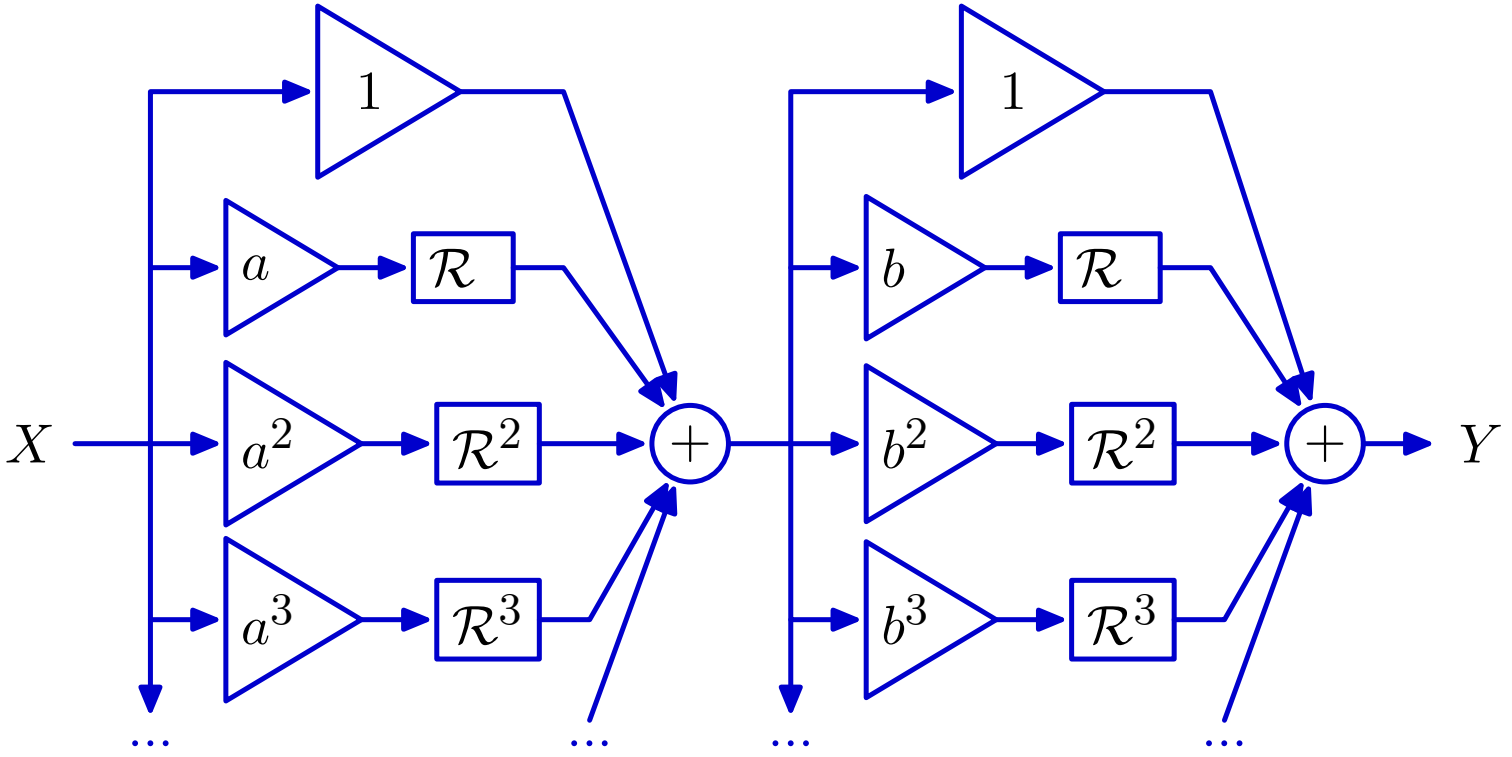

Graphical representation of polynomial multiplication.

$$\frac{Y}{X} = (1 + a\mathcal{R} + a^2\mathcal{R}^2 + a^3\mathcal{R}^3 + \cdots) \times (1 + b\mathcal{R} + b^2\mathcal{R}^2 + b^3\mathcal{R}^3 + \cdots)$$

Collect terms of equal order:

$$\frac{Y}{X} = 1 + (a+b)\mathcal{R} + (a^2 + ab + b^2)\mathcal{R}^2 + (a^3 + a^2b + ab^2 + b^3)\mathcal{R}^3 + \cdots$$

Multiplying Polynomials

Tabular representation of polynomial multiplication.

$$(1 + a\mathcal{R} + a^2\mathcal{R}^2 + a^3\mathcal{R}^3 + \cdots) \times (1 + b\mathcal{R} + b^2\mathcal{R}^2 + b^3\mathcal{R}^3 + \cdots)$$

	1	$b\mathcal{R}$	$b^2\mathcal{R}^2$	$b^3\mathcal{R}^3$	$\cdots$
1	1	$b\mathcal{R}$	$b^2\mathcal{R}^2$	$b^3\mathcal{R}^3$	$\cdots$
$a\mathcal{R}$	$a\mathcal{R}$	$ab\mathcal{R}^2$	$ab^2\mathcal{R}^3$	$ab^3\mathcal{R}^4$	$\cdots$
$a^2\mathcal{R}^2$	$a^2\mathcal{R}^2$	$a^2b\mathcal{R}^3$	$a^2b^2\mathcal{R}^4$	$a^2b^3\mathcal{R}^5$	$\cdots$
$a^3\mathcal{R}^3$	$a^3\mathcal{R}^3$	$a^3b\mathcal{R}^4$	$a^3b^2\mathcal{R}^5$	$a^3b^3\mathcal{R}^6$	$\cdots$
$\cdots$	$\cdots$	$\cdots$	$\cdots$	$\cdots$	$\cdots$

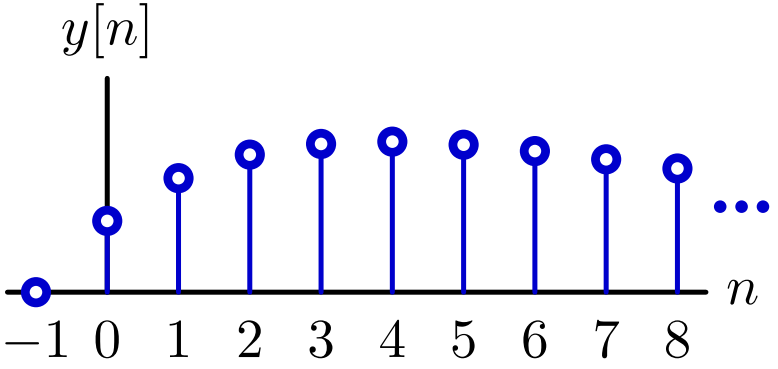

Group same powers of $\mathcal{R}$ by following reverse diagonals:

$$\frac{Y}{X} = 1 + (a+b)\mathcal{R} + (a^2 + ab + b^2)\mathcal{R}^2 + (a^3 + a^2b + ab^2 + b^3)\mathcal{R}^3 + \cdots$$

Partial Fractions

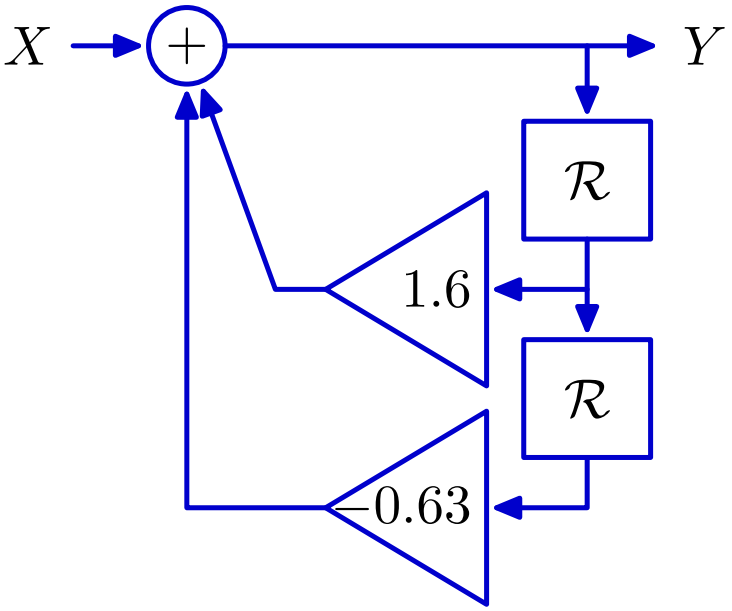

Use partial fractions to rewrite as a **sum** of simpler parts.

$$\frac{Y}{X} = \frac{1}{1 - 1.6\mathcal{R} + 0.63\mathcal{R}^2} = \frac{1}{(1 - 0.9\mathcal{R})(1 - 0.7\mathcal{R})} = \frac{4.5}{1 - 0.9\mathcal{R}} - \frac{3.5}{1 - 0.7\mathcal{R}}$$

Second-Order Systems: Equivalent Forms

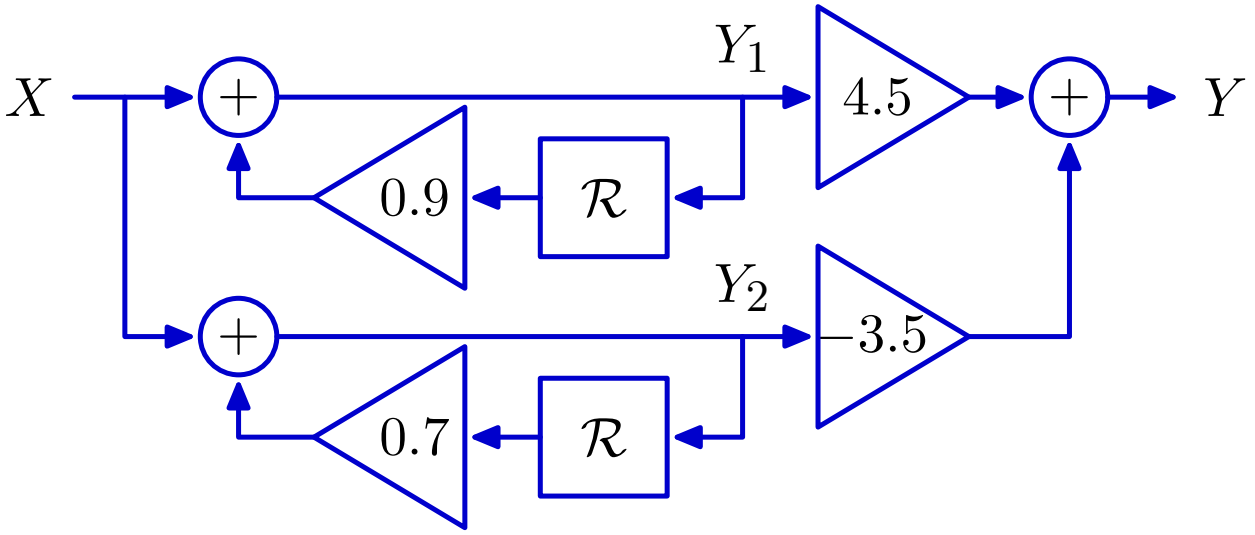

The sum of simpler parts suggests a parallel implementation.

$$\frac{Y}{X} = \frac{4.5}{1 - 0.9\mathcal{R}} - \frac{3.5}{1 - 0.7\mathcal{R}}$$

If $x[n] = \delta[n]$ then $y_1[n] = 0.9^n$ and $y_2[n] = 0.7^n$ for $n \geq 0$.

Thus, $y[n] = 4.5(0.9)^n - 3.5(0.7)^n$ for $n \geq 0$.

Partial Fractions

Graphical representation of the **sum** of geometric sequences.

$y_1[n] = 0.9^n$ for $n \geq 0$

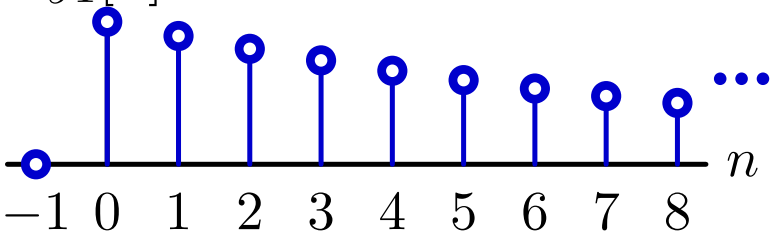

$y_2[n] = 0.7^n$ for $n \geq 0$

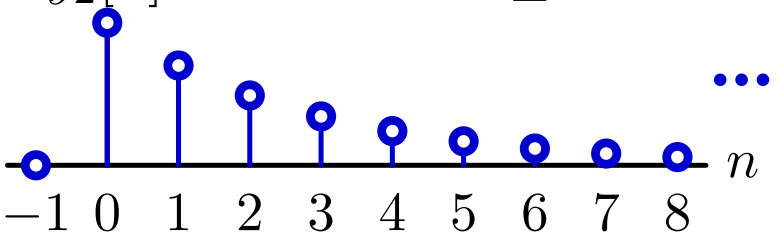

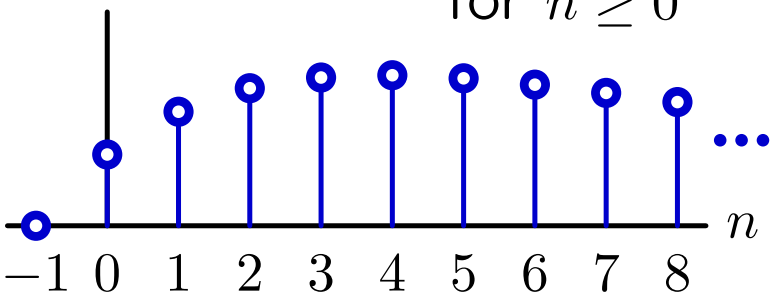

$y[n] = 4.5(0.9)^n - 3.5(0.7)^n$
for $n \geq 0$

Partial Fractions

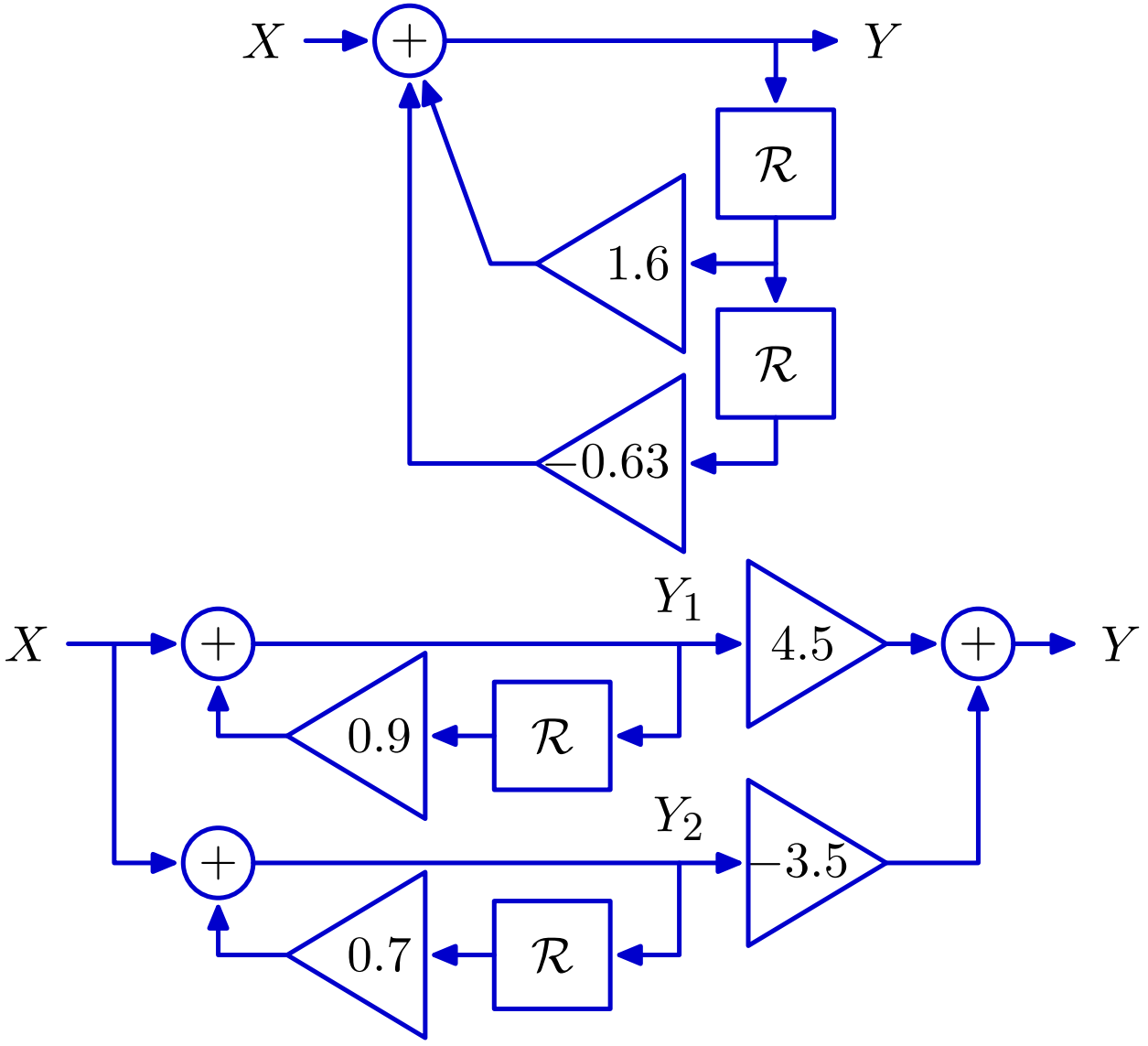

Partial fractions provides a remarkable equivalence.

→ follows from thinking about system as polynomial (factoring).

Poles

The key to simplifying a higher-order system is identifying its **poles**.

Poles are the roots of the denominator of the system functional when $\mathcal{R} \to \frac{1}{z}$.

Start with system functional:

$$\frac{Y}{X} = \frac{1}{1 - 1.6\mathcal{R} + 0.63\mathcal{R}^2} = \frac{1}{(1-p_0\mathcal{R})(1-p_1\mathcal{R})} = \frac{1}{\underbrace{(1-0.7\mathcal{R})}_{p_0=0.7}\underbrace{(1-0.9\mathcal{R})}_{p_1=0.9}}$$

Substitute $\mathcal{R} \to \dfrac{1}{z}$ and find roots of denominator:

$$\frac{Y}{X} = \frac{1}{1 - \dfrac{1.6}{z} + \dfrac{0.63}{z^2}} = \frac{z^2}{z^2 - 1.6z + 0.63} = \frac{z^2}{\underbrace{(z-0.7)}_{z_0=0.7}\underbrace{(z-0.9)}_{z_1=0.9}}$$

The poles are at 0.7 and 0.9.

Check Yourself

Consider the system described by

$$y[n] = -\frac{1}{4}y[n-1] + \frac{1}{8}y[n-2] + x[n-1] - \frac{1}{2}x[n-2]$$

How many of the following are true?

1. The unit sample response converges to zero.
2. There are poles at $z = \frac{1}{2}$ and $z = \frac{1}{4}$.
3. There is a pole at $z = \frac{1}{2}$.
4. There are two poles.
5. None of the above

Check Yourself

$$y[n] = -\frac{1}{4}y[n-1] + \frac{1}{8}y[n-2] + x[n-1] - \frac{1}{2}x[n-2]$$

$$\left(1 + \frac{1}{4}\mathcal{R} - \frac{1}{8}\mathcal{R}^2\right) Y = \left(\mathcal{R} - \frac{1}{2}\mathcal{R}^2\right) X$$

$$H(\mathcal{R}) = \frac{Y}{X} = \frac{\mathcal{R} - \frac{1}{2}\mathcal{R}^2}{1 + \frac{1}{4}\mathcal{R} - \frac{1}{8}\mathcal{R}^2}$$

$$= \frac{\frac{1}{z} - \frac{1}{2}\frac{1}{z^2}}{1 + \frac{1}{4}\frac{1}{z} - \frac{1}{8}\frac{1}{z^2}} = \frac{z - \frac{1}{2}}{z^2 + \frac{1}{4}z - \frac{1}{8}} = \frac{z - \frac{1}{2}}{\left(z + \frac{1}{2}\right)\left(z - \frac{1}{4}\right)}$$

1. The unit sample response converges to zero.
2. There are poles at $z = \frac{1}{2}$ and $z = \frac{1}{4}$.
3. There is a pole at $z = \frac{1}{2}$.
4. There are two poles.
5. None of the above

Check Yourself

$$y[n] = -\frac{1}{4}y[n-1] + \frac{1}{8}y[n-2] + x[n-1] - \frac{1}{2}x[n-2]$$

$$\left(1 + \frac{1}{4}\mathcal{R} - \frac{1}{8}\mathcal{R}^2\right) Y = \left(\mathcal{R} - \frac{1}{2}\mathcal{R}^2\right) X$$

$$H(\mathcal{R}) = \frac{Y}{X} = \frac{\mathcal{R} - \frac{1}{2}\mathcal{R}^2}{1 + \frac{1}{4}\mathcal{R} - \frac{1}{8}\mathcal{R}^2}$$

$$= \frac{\frac{1}{z} - \frac{1}{2}\frac{1}{z^2}}{1 + \frac{1}{4}\frac{1}{z} - \frac{1}{8}\frac{1}{z^2}} = \frac{z - \frac{1}{2}}{z^2 + \frac{1}{4}z - \frac{1}{8}} = \frac{z - \frac{1}{2}}{\left(z + \frac{1}{2}\right)\left(z - \frac{1}{4}\right)}$$

1. The unit sample response converges to zero. ✓
2. There are poles at $z = \frac{1}{2}$ and $z = \frac{1}{4}$. ✗
3. There is a pole at $z = \frac{1}{2}$. ✗
4. There are two poles. ✓
5. None of the above ✗

Check Yourself

Consider the system described by

$$y[n] = -\frac{1}{4}y[n-1] + \frac{1}{8}y[n-2] + x[n-1] - \frac{1}{2}x[n-2]$$

How many of the following are true? 2

1. The unit sample response converges to zero.
2. There are poles at $z = \frac{1}{2}$ and $z = \frac{1}{4}$.
3. There is a pole at $z = \frac{1}{2}$.
4. There are two poles.
5. None of the above

Population Growth

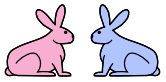

Population Growth

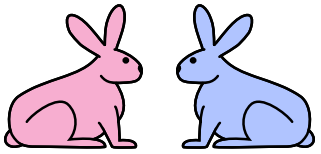

Population Growth

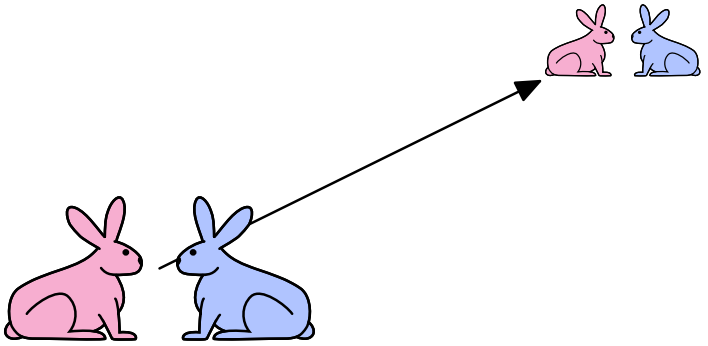

Population Growth

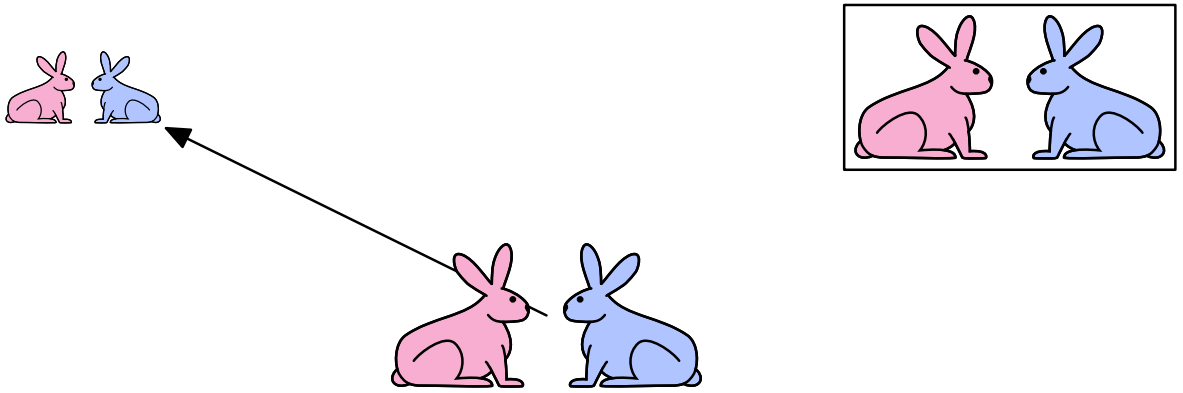

Population Growth

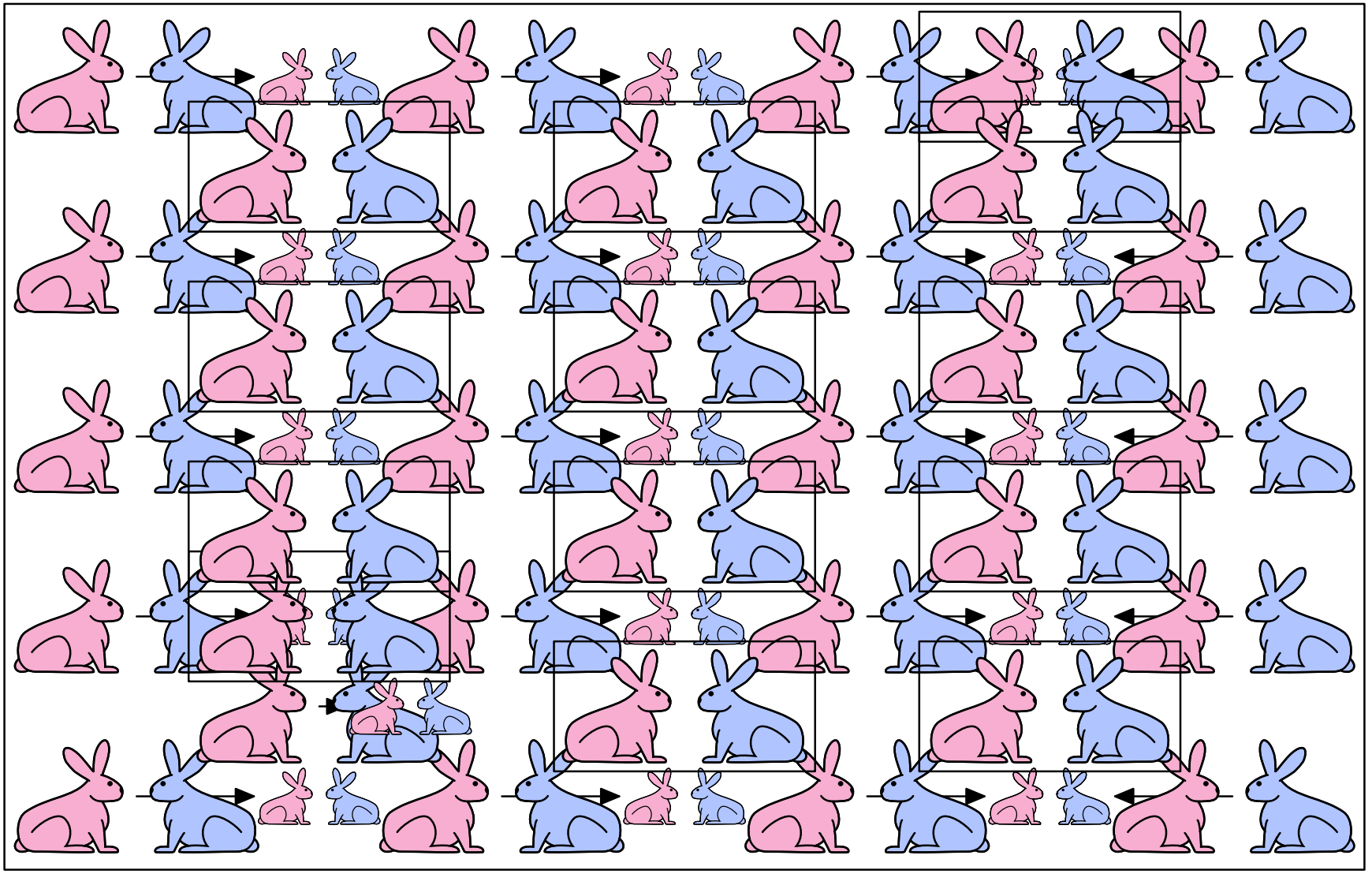

Check Yourself

What are the pole(s) of the Fibonacci system?

1. 1
2. 1 and -1
3. -1 and -2
4. $1.618\ldots$ and $-0.618\ldots$
5. none of the above

Check Yourself

What are the pole(s) of the Fibonacci system?

Difference equation for Fibonacci system:

$$y[n] = x[n] + y[n-1] + y[n-2]$$

System functional:

$$H = \frac{Y}{X} = \frac{1}{1 - \mathcal{R} - \mathcal{R}^2}$$

Denominator is second order $\rightarrow$ 2 poles.

Check Yourself

Find the poles by substituting $\mathcal{R} \to 1/z$ in system functional.

$$H = \frac{Y}{X} = \frac{1}{1 - \mathcal{R} - \mathcal{R}^2} \to \frac{1}{1 - \frac{1}{z} - \frac{1}{z^2}} = \frac{z^2}{z^2 - z - 1}$$

Poles are at

$$z = \frac{1 \pm \sqrt{5}}{2} = \quad \phi \quad \text{or} \quad -\frac{1}{\phi}$$

where ϕ represents the "golden ratio"

$$\phi = \frac{1 + \sqrt{5}}{2} \approx 1.618$$

The two poles are at

$$z_0 = \phi \approx 1.618 \quad \text{and} \quad z_1 = -\frac{1}{\phi} \approx -0.618$$

Check Yourself

What are the pole(s) of the Fibonacci system? 4

1. 1
2. 1 and -1
3. -1 and -2
4. $1.618\ldots$ and $-0.618\ldots$
5. none of the above

Example: Fibonacci's Bunnies

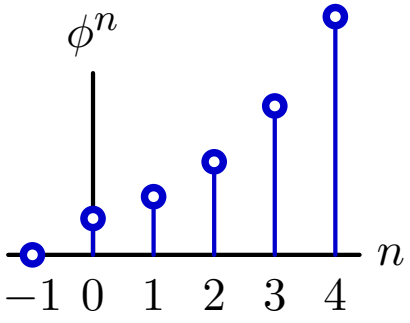

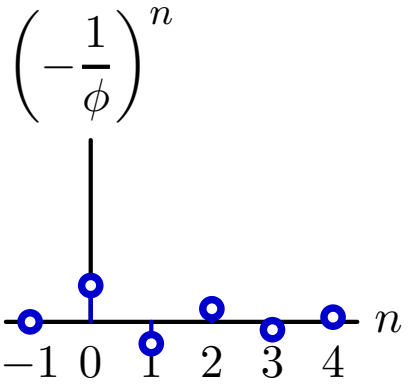

Each pole corresponds to a fundamental mode.

$$\phi \approx 1.618 \quad \text{and} \quad -\frac{1}{\phi} \approx -0.618$$

One mode diverges, one mode oscillates!

Example: Fibonacci's Bunnies

The unit-sample response of the Fibonacci system can be written as a weighted sum of fundamental modes.

$$H = \frac{Y}{X} = \frac{1}{1 - \mathcal{R} - \mathcal{R}^2} = \frac{\frac{\phi}{\sqrt{5}}}{1 - \phi\mathcal{R}} + \frac{\frac{1}{\phi\sqrt{5}}}{1 + \frac{1}{\phi}\mathcal{R}}$$

$$h[n] = \frac{\phi}{\sqrt{5}}\phi^n + \frac{1}{\phi\sqrt{5}}(-\phi)^{-n}; \quad n \geq 0$$

But we already know that $h[n]$ is the Fibonacci sequence f:

$$f : 1, 1, 2, 3, 5, 8, 13, 21, 34, 55, 89, \ldots$$

Therefore we can calculate $f[n]$ without knowing $f[n-1]$ or $f[n-2]$!

Complex Poles

What if a pole has a non-zero imaginary part?

Example:

$$\begin{aligned}\frac{Y}{X} &= \frac{1}{1-\mathcal{R}+\mathcal{R}^2} \\ &= \frac{1}{1-\frac{1}{z}+\frac{1}{z^2}} = \frac{z^2}{z^2-z+1}\end{aligned}$$

Poles are $z = \frac{1}{2} \pm \frac{\sqrt{3}}{2} j = e^{\pm j\pi/3}$.

What are the implications of complex poles?

Complex Poles

Partial fractions work even when the poles are complex.

$$\frac{Y}{X} = \frac{1}{1 - e^{j\pi/3}\mathcal{R}} \times \frac{1}{1 - e^{-j\pi/3}\mathcal{R}} = \frac{1}{j\sqrt{3}} \left(\frac{e^{j\pi/3}}{1 - e^{j\pi/3}\mathcal{R}} - \frac{e^{-j\pi/3}}{1 - e^{-j\pi/3}\mathcal{R}} \right)$$

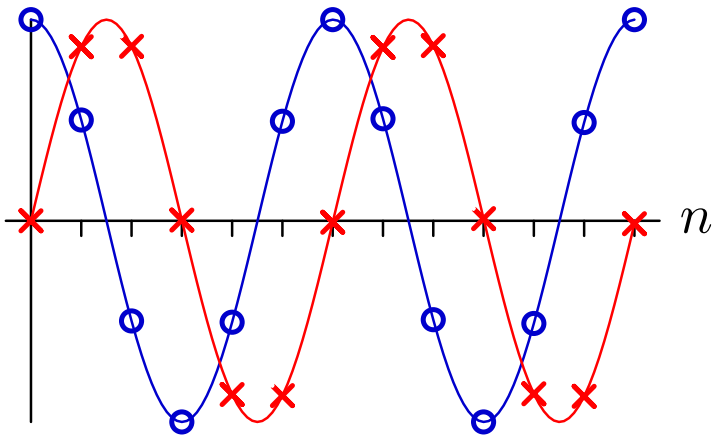

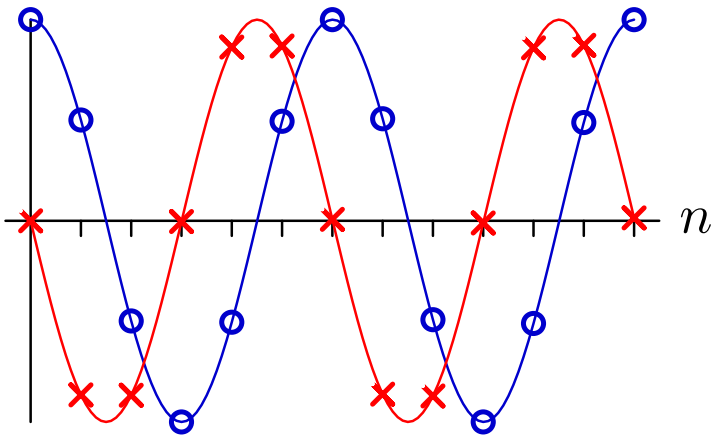

There are two fundamental modes (both geometric sequences):

$$e^{jn\pi/3} = \cos(n\pi/3) + j\sin(n\pi/3) \quad \text{and} \quad e^{-jn\pi/3} = \cos(n\pi/3) - j\sin(n\pi/3)$$

Complex Poles

Complex modes are easier to visualize in the complex plane.

$$e^{jn\pi/3} = \cos(n\pi/3) + j\sin(n\pi/3)$$

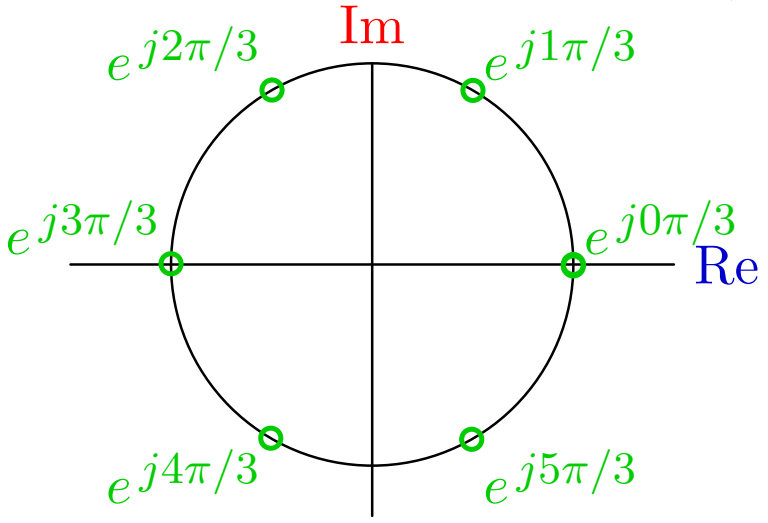

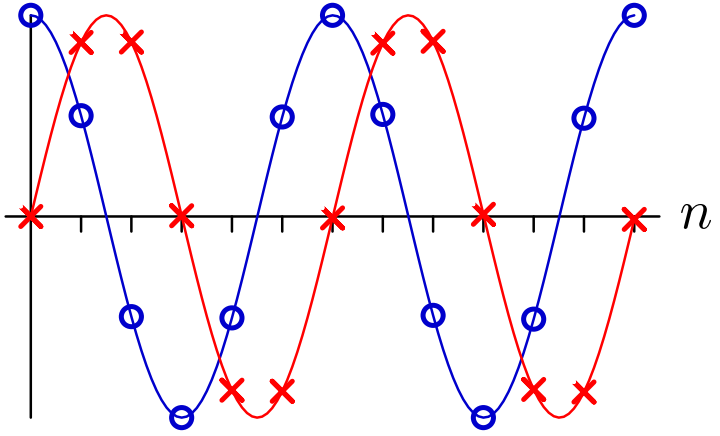

$$e^{-jn\pi/3} = \cos(n\pi/3) - j\sin(n\pi/3)$$

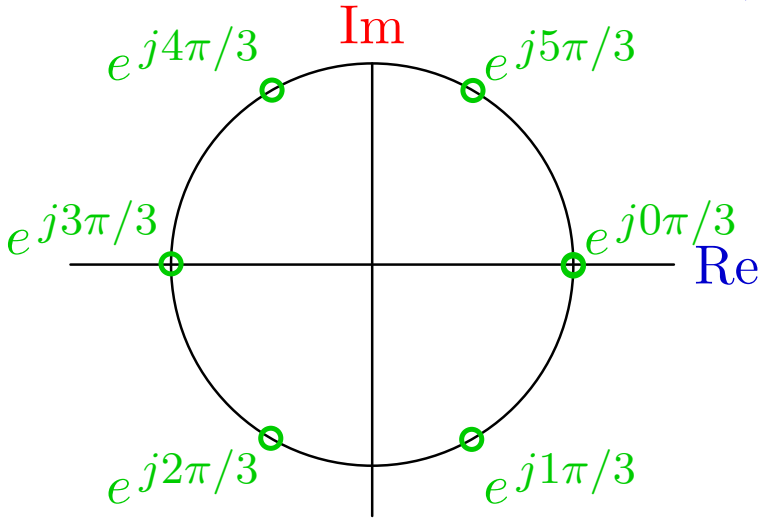

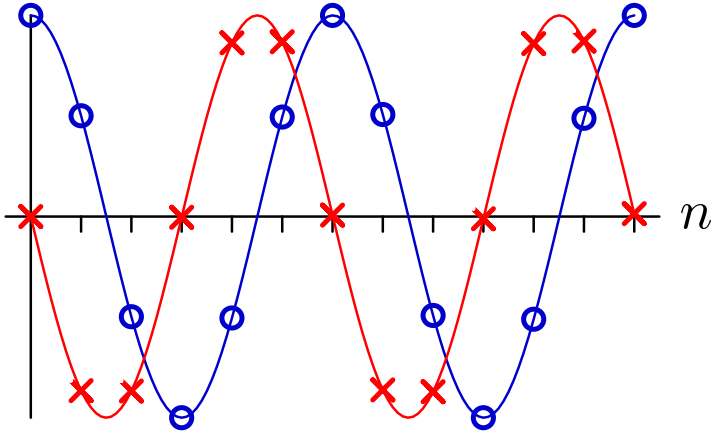

Complex Poles

The output of a "real" system has real values.

$$y[n] = x[n] + y[n-1] - y[n-2]$$

$$\begin{aligned} H = \frac{Y}{X} &= \frac{1}{1 - \mathcal{R} + \mathcal{R}^2} \\ &= \frac{1}{1 - e^{j\pi/3}\mathcal{R}} \times \frac{1}{1 - e^{-j\pi/3}\mathcal{R}} \\ &= \frac{1}{j\sqrt{3}} \left(\frac{e^{j\pi/3}}{1 - e^{j\pi/3}\mathcal{R}} - \frac{e^{-j\pi/3}}{1 - e^{-j\pi/3}\mathcal{R}} \right) \end{aligned}$$

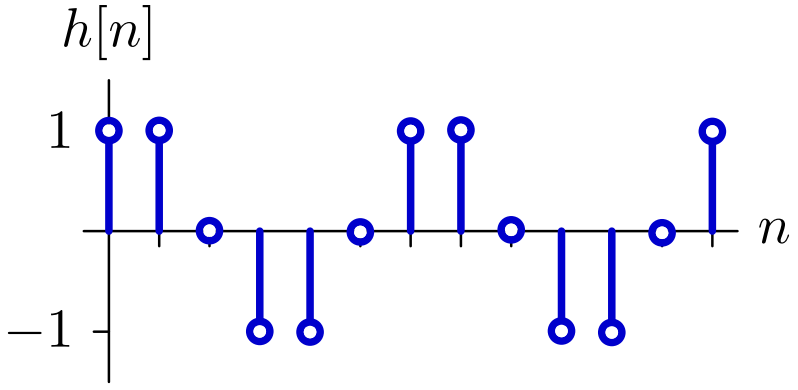

$$h[n] = \frac{1}{j\sqrt{3}} \left(e^{j(n+1)\pi/3} - e^{-j(n+1)\pi/3} \right) = \frac{2}{\sqrt{3}} \sin \frac{(n+1)\pi}{3}$$

Check Yourself

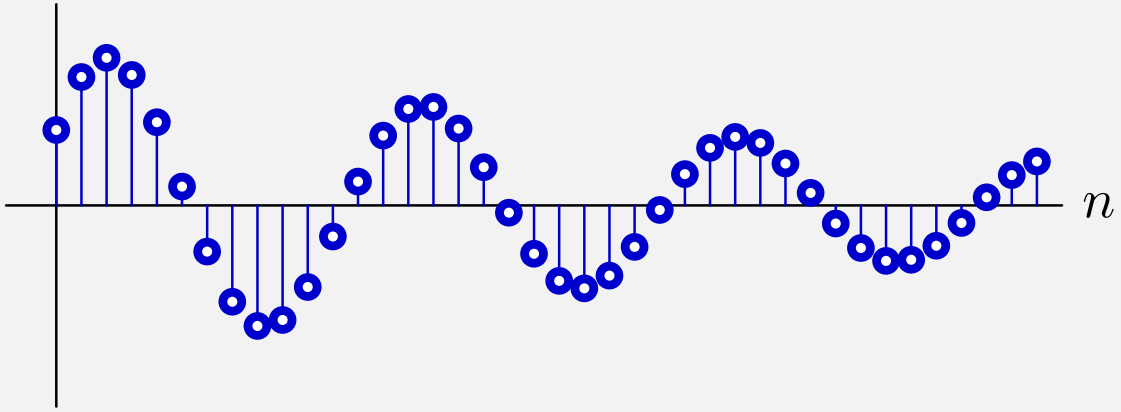

Unit-sample response of a system with poles at $z = re^{\pm j\Omega}$.

Which of the following is/are true?

1. $r < 0.5$ and $\Omega \approx 0.5$
2. $0.5 < r < 1$ and $\Omega \approx 0.5$
3. $r < 0.5$ and $\Omega \approx 0.08$
4. $0.5 < r < 1$ and $\Omega \approx 0.08$
5. none of the above

Check Yourself

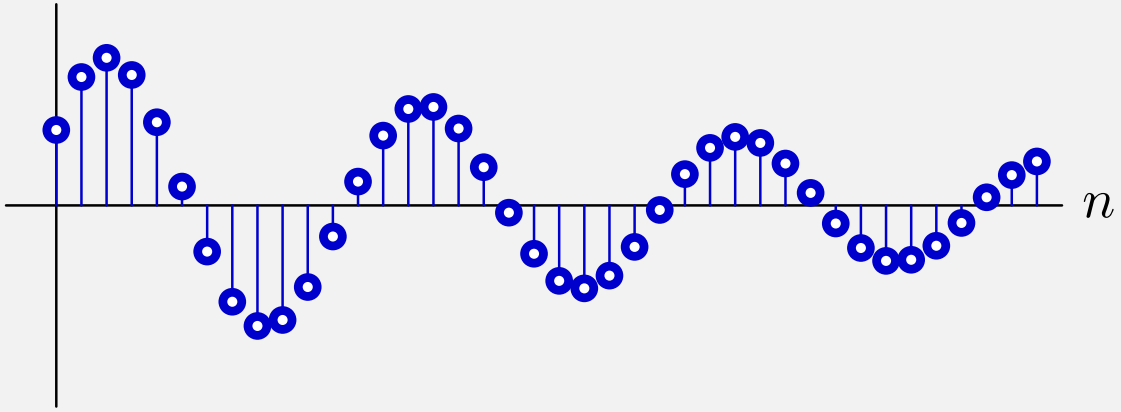

Unit-sample response of a system with poles at $z = re^{\pm j\Omega}$.

Which of the following is/are true? 2

1. $r < 0.5$ and $\Omega \approx 0.5$
2. $0.5 < r < 1$ and $\Omega \approx 0.5$
3. $r < 0.5$ and $\Omega \approx 0.08$
4. $0.5 < r < 1$ and $\Omega \approx 0.08$
5. none of the above

Check Yourself

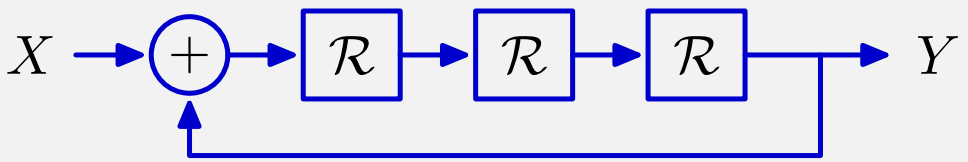

How many of the following statements are true?

1. This system has 3 fundamental modes.
2. All of the fundamental modes can be written as geometrics.
3. Unit-sample response is $y[n] : 0, 0, 0, 1, 0, 0, 1, 0, 0, 1, 0, 0, 1 \ldots$
4. Unit-sample response is $y[n] : 1, 0, 0, 1, 0, 0, 1, 0, 0, 1, 0, 0, 1 \ldots$
5. One of the fundamental modes of this system is the unit step.

Check Yourself

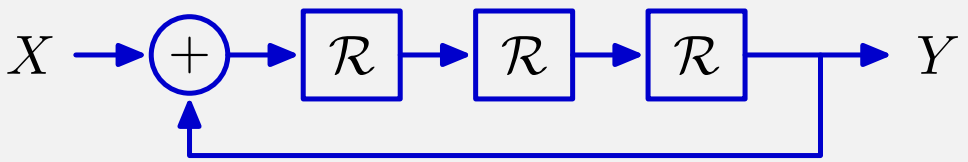

How many of the following statements are true? 4

1. This system has 3 fundamental modes.
2. All of the fundamental modes can be written as geometrics.
3. Unit-sample response is $y[n] : 0, 0, 0, 1, 0, 0, 1, 0, 0, 1, 0, 0, 1 \ldots$
4. Unit-sample response is $y[n] : 1, 0, 0, 1, 0, 0, 1, 0, 0, 1, 0, 0, 1 \ldots$
5. One of the fundamental modes of this system is the unit step.

Summary

Systems composed of adders, gains, and delays can be characterized by their poles.

The poles of a system determine its fundamental modes.

The unit-sample response of a system can be expressed as a weighted sum of fundamental modes.

These properties follow from a polynomial interpretation of the system functional.

MIT OpenCourseWare
http://ocw.mit.edu

6.003 Signals and Systems

Fall 2011

For information about citing these materials or our Terms of Use, visit: http://ocw.mit.edu/terms.